Areas – Shaded Regions

Strategy – Find the area of the regions, subtract the smaller region from the larger and what is left I the shaded region.

Find the area of the shaded regions.

1.

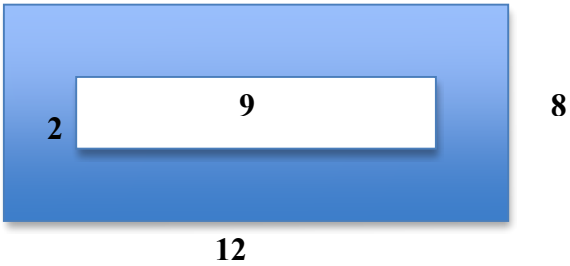

2.

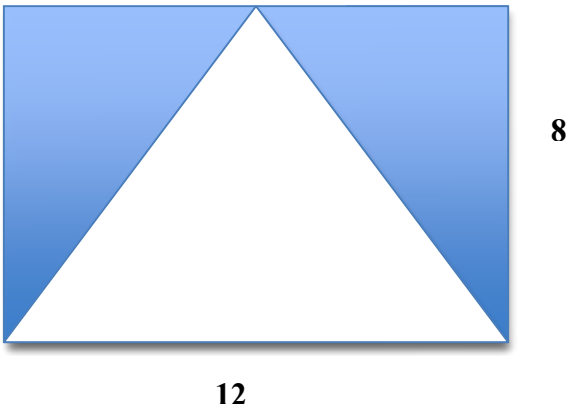

3.

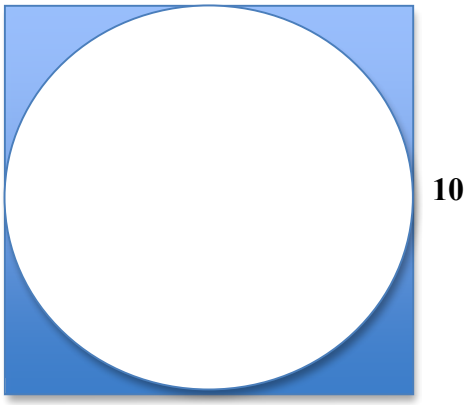

4.

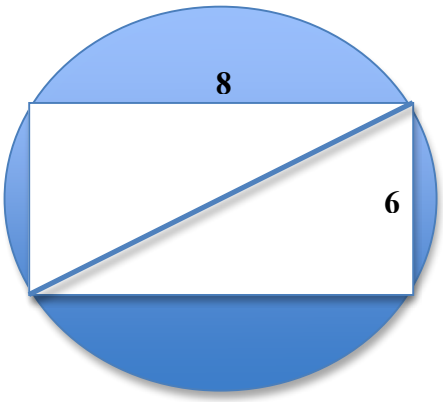

5.

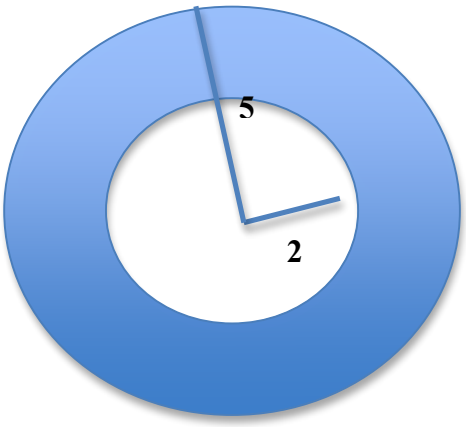